Problem 1: Electrical conductivity in two dimensions (10 points)

Write the numbers from 0 to 9 in the following table (this is just to help the marker read your handwriting):

0	1	2	3	4	5	6	7	8	9

Part A. Four-point-probe (4PP) measurements (1.2 points)

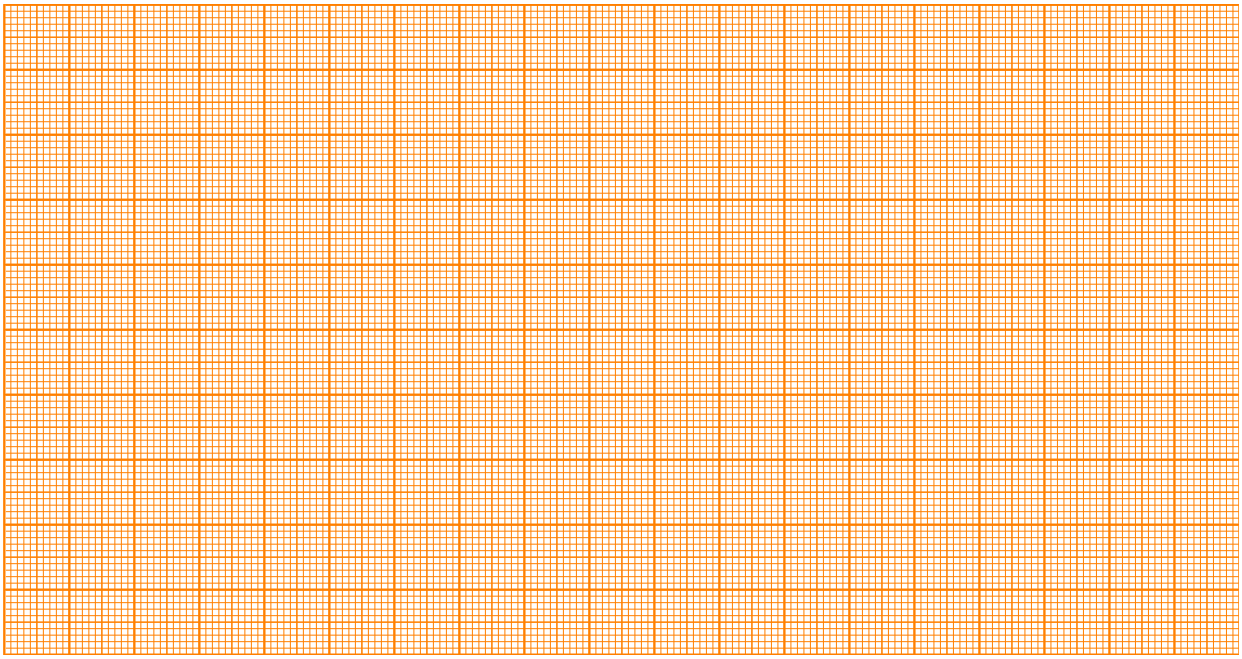

Graph A.1: I vs. V

A.1 (0.6 pt)

$s =$

I	V	I	V

Plot your data into **Graph A.1**.

A.2 (0.2 pt)

$R =$

A.3 (0.4 pt)

$\Delta R =$

Part B. Sheet resistivity (0.3 points)

B.1 (0.3 pt)

$\rho_\square \equiv \rho_\infty =$

Part C. Measurements for different sample dimensions (3.2 points)

C.1 (3 pt)

$s =$

$\rho_\infty =$

The empty columns can be used for intermediate results.

w/s						$\hat{R}$

C.2 (0.2 pt)
Use Table **C.1** for your results.

Part D. Geometrical correction factor (1.9 points)

D.1 (1.0 pt)
Plot your data on the appropriate graph paper: linear (Graph **D.1a**), semi-logarithmic (**D.1b**) **or** double-logarithmic (**D.1c**) on the following pages.

D.2 (0.9 pt)

$a =$

$b =$

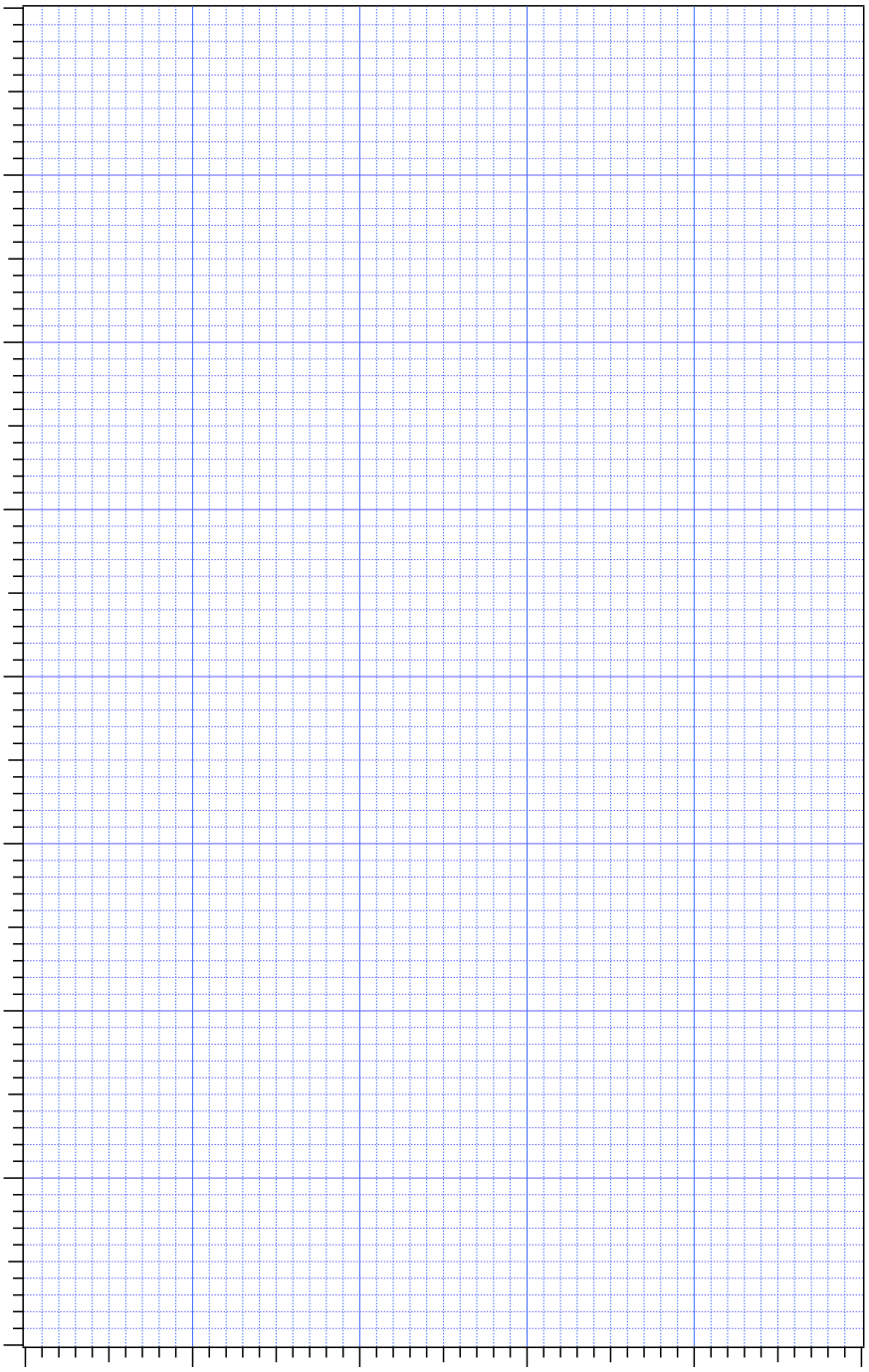

Graph D.1a: linear scale:

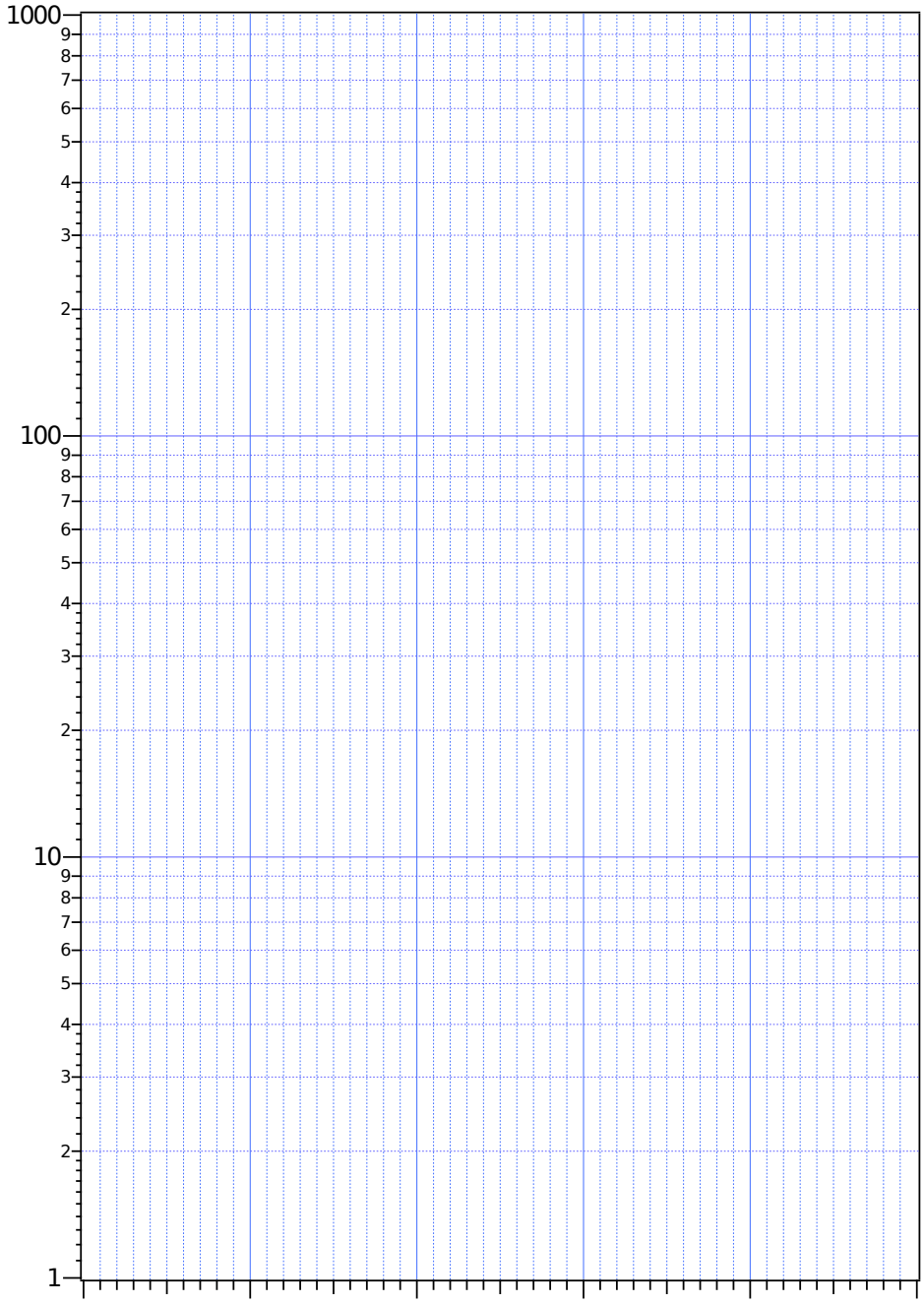

Graph D.1b: semi-log scale:

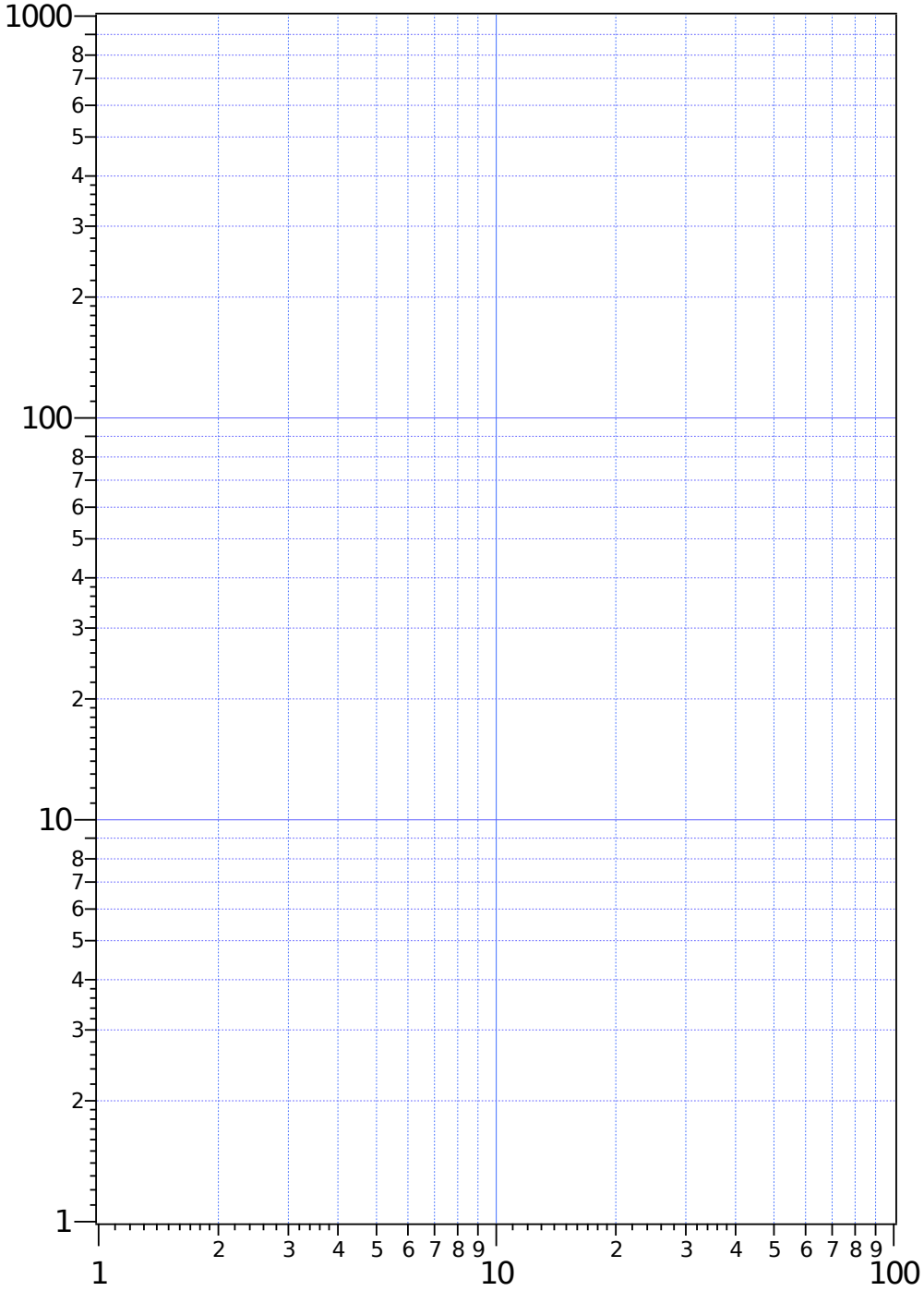

Graph D1c: double-log scale:

Part E. The silicon wafer and the van der Pauw-method (3.4 points)

Note the number of your wafer here:

E.1 (0.4 pt)

I	V	I	V

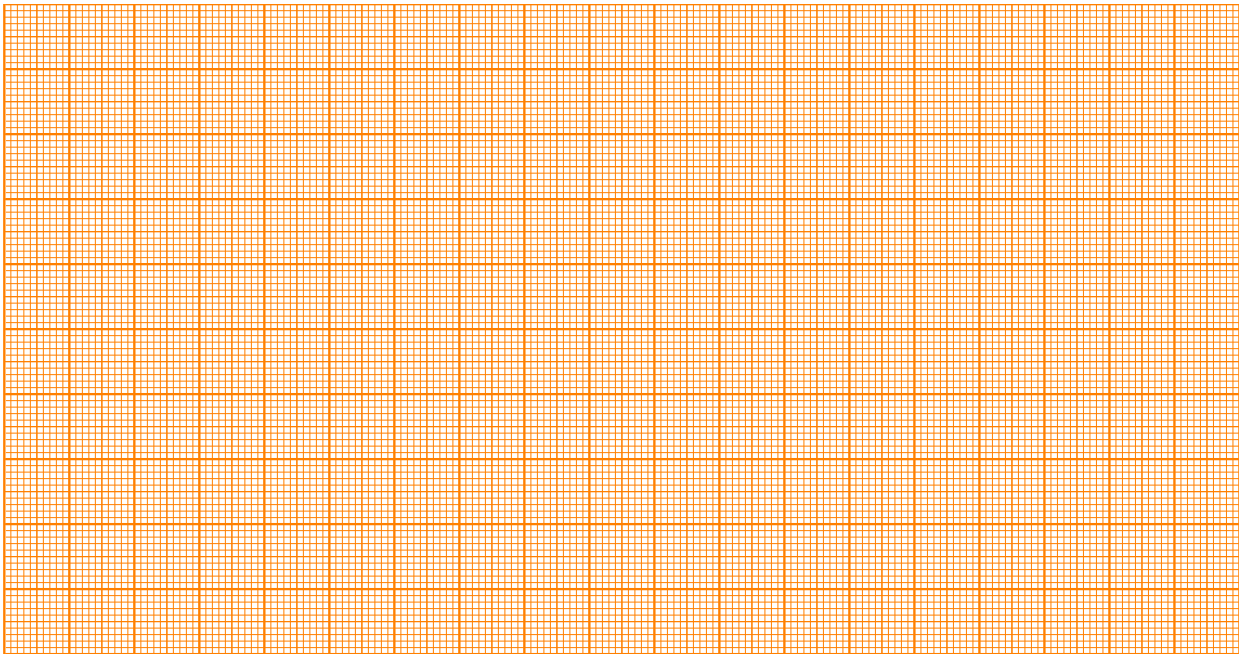

Graph E.2: I vs V

E.2 (0.4 pt)

$R_{4PP} =$

E.3 (0.2 pt)

$w =$ $\rightarrow w/s =$ $f(w/s) =$

E.4 (0.1 pt)

$\rho_{\square}(\mathrm{4PP})$

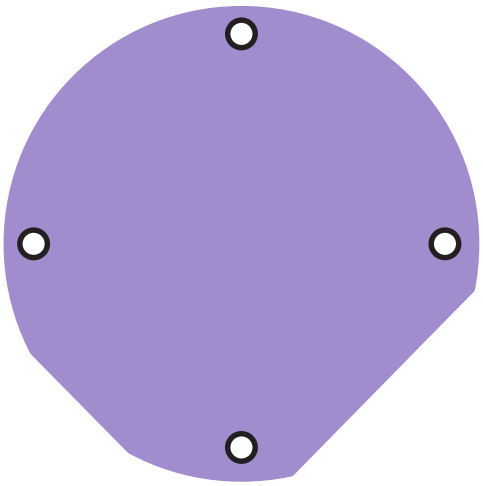

E.5 (0.6 pt)

Sketch (orientation of the current):

I	V

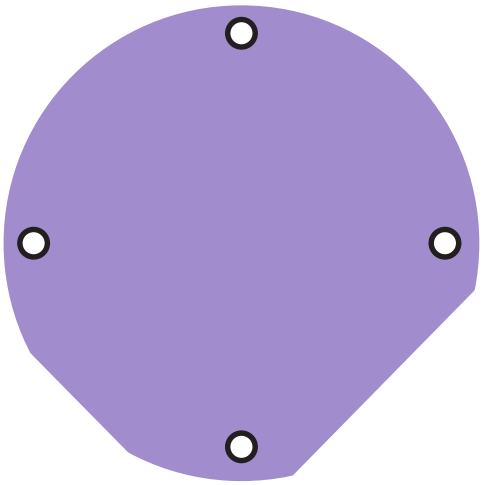

E.6 (0.6 pt)

Sketch (orientation of the current):

I	V

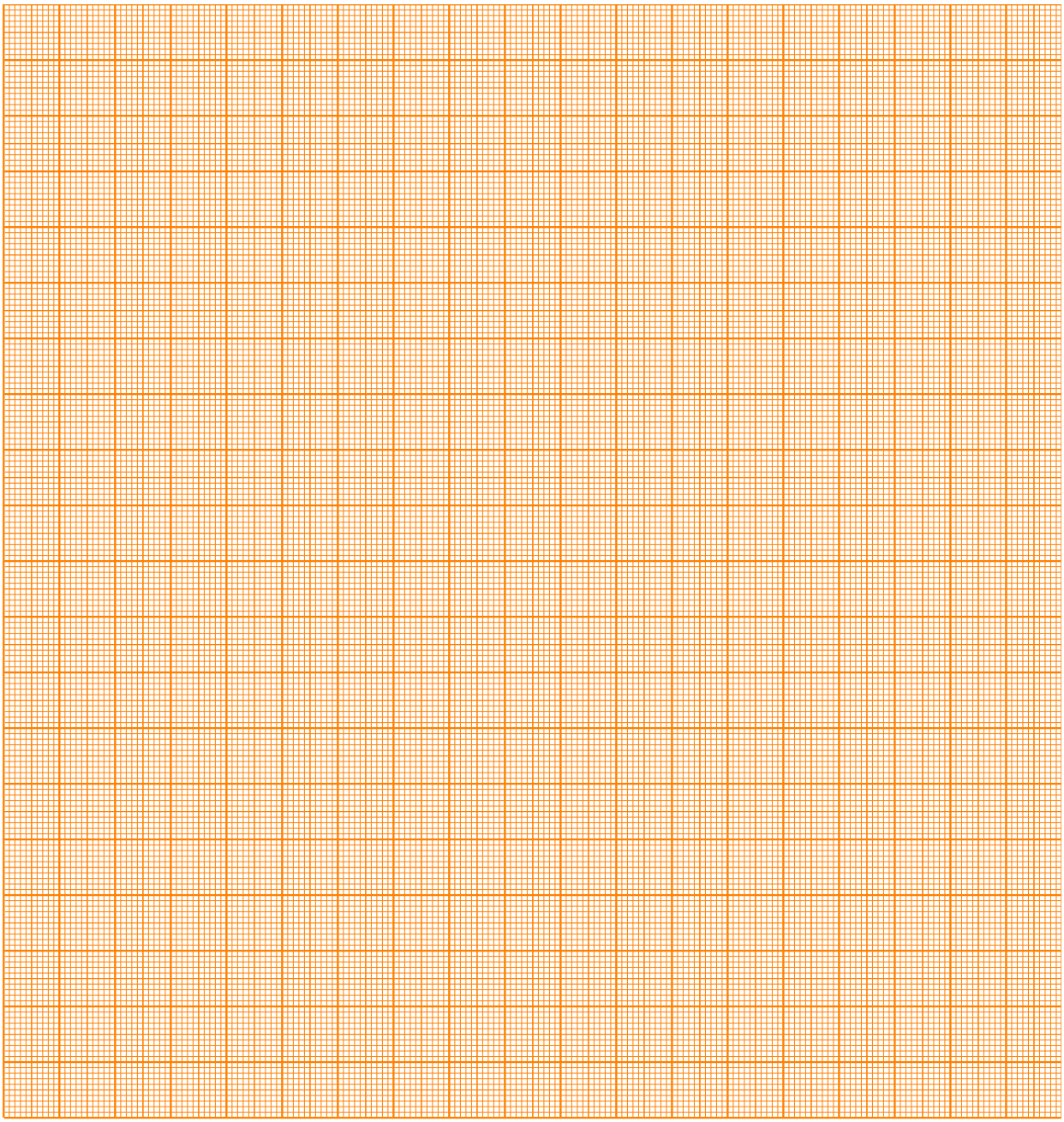

Graph E.7: I vs. V

E.7 (0.5 pt)

$\langle R \rangle =$

E.8 (0.4 pt)
Calculation:

$\rho_{\square}(\mathrm{vdP}) =$

E.9 (0.1 pt)

$\frac{\Delta\rho_{\square}}{\rho_{\square}(\mathrm{vdP})} =$ $=$ $\%$

E.10 (0.1 pt)

Resistivity of the Cr thin film $\rho =$