ពិសោធន៍ទី១: លក្ខណៈចំលងអគ្គិសនីក្នុងពីរវិមាត្រ

Write the numbers from 0 to 9 in the following table:

0	1	2	3	4	5	6	7	8	9

Part A. "Warm-up" (1 points)

A.1 (0.2 pt)
Drawing:

A.2 (0.4 pt)

I			

A.3 (0.1 pt)

A.4 (0.1 pt)

A.5 (0.1 pt)

A.6 (0.1 pt)

B.1 (0.6 pt)

B.2 (0.1 pt)

B.3 (0.4 pt)

C.1 (0.1 pt)

D.1 (3 pt)

D.2 (0.2 pt)

E.1 (1.0 pt)

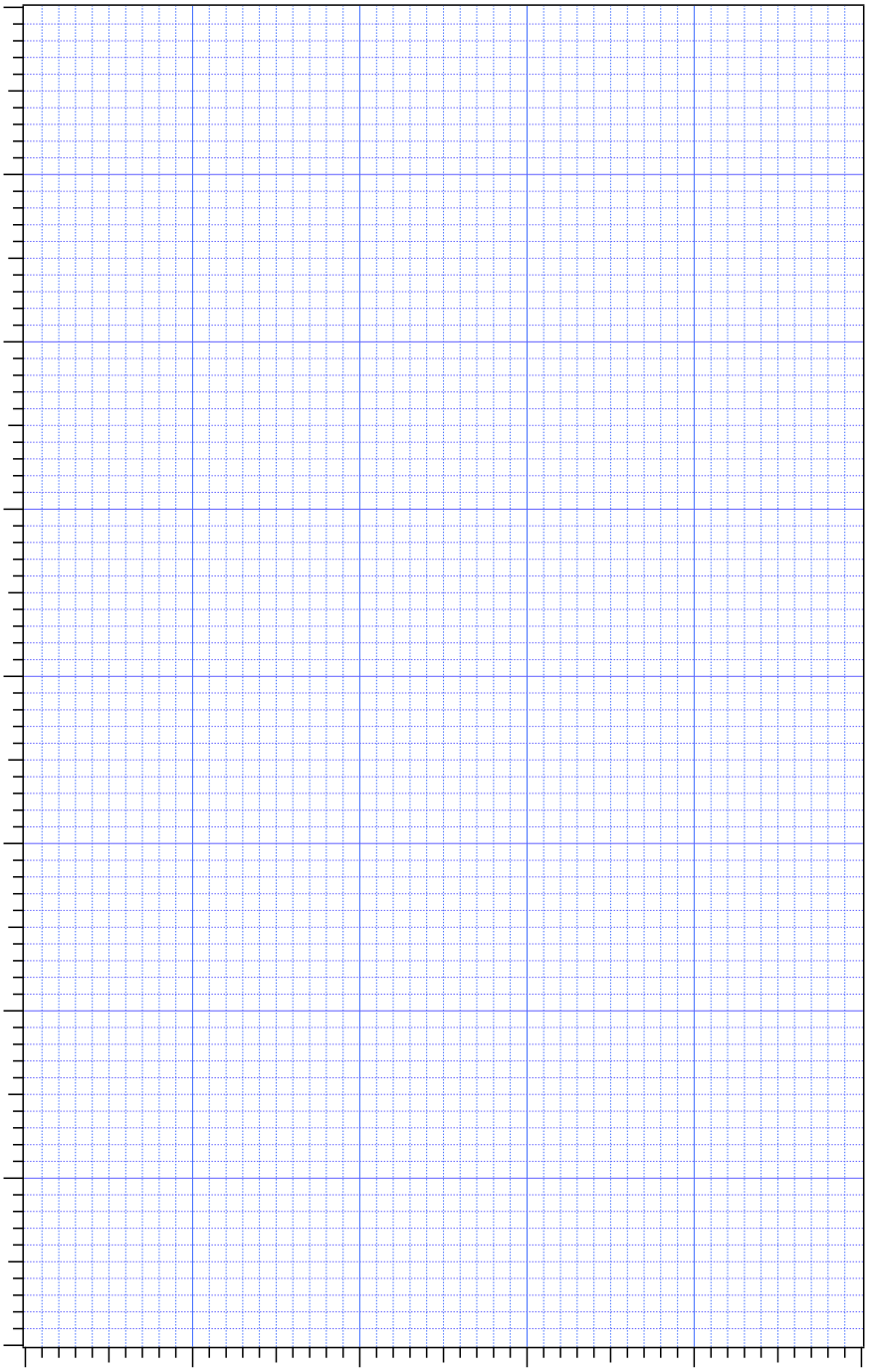

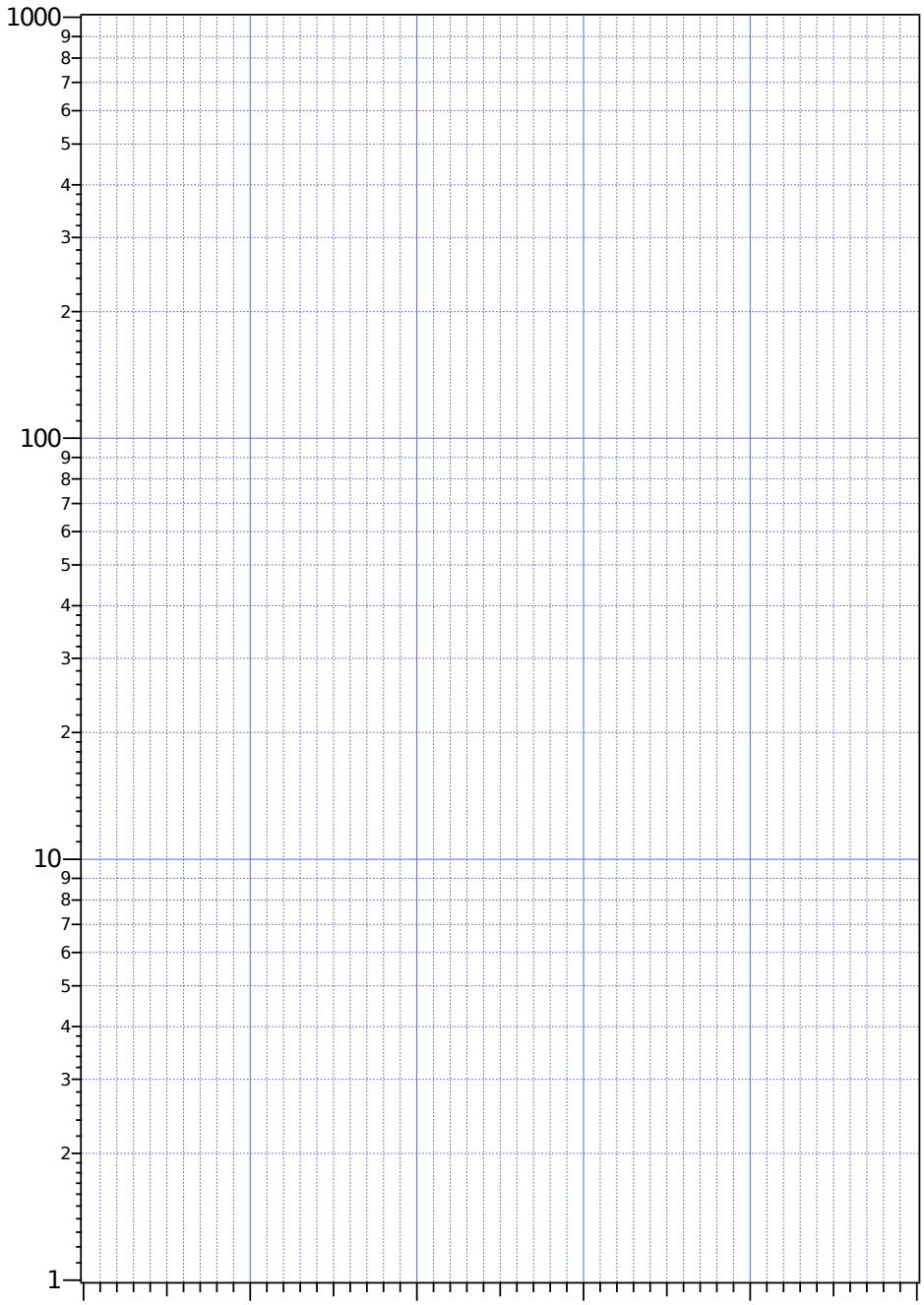

E.2 (0.6 pt)

1000
9
8
7
6
5
4
3
2
100
9
8
7
6
5
4
3
2
10
9
8
7
6
5
4
3
2
1

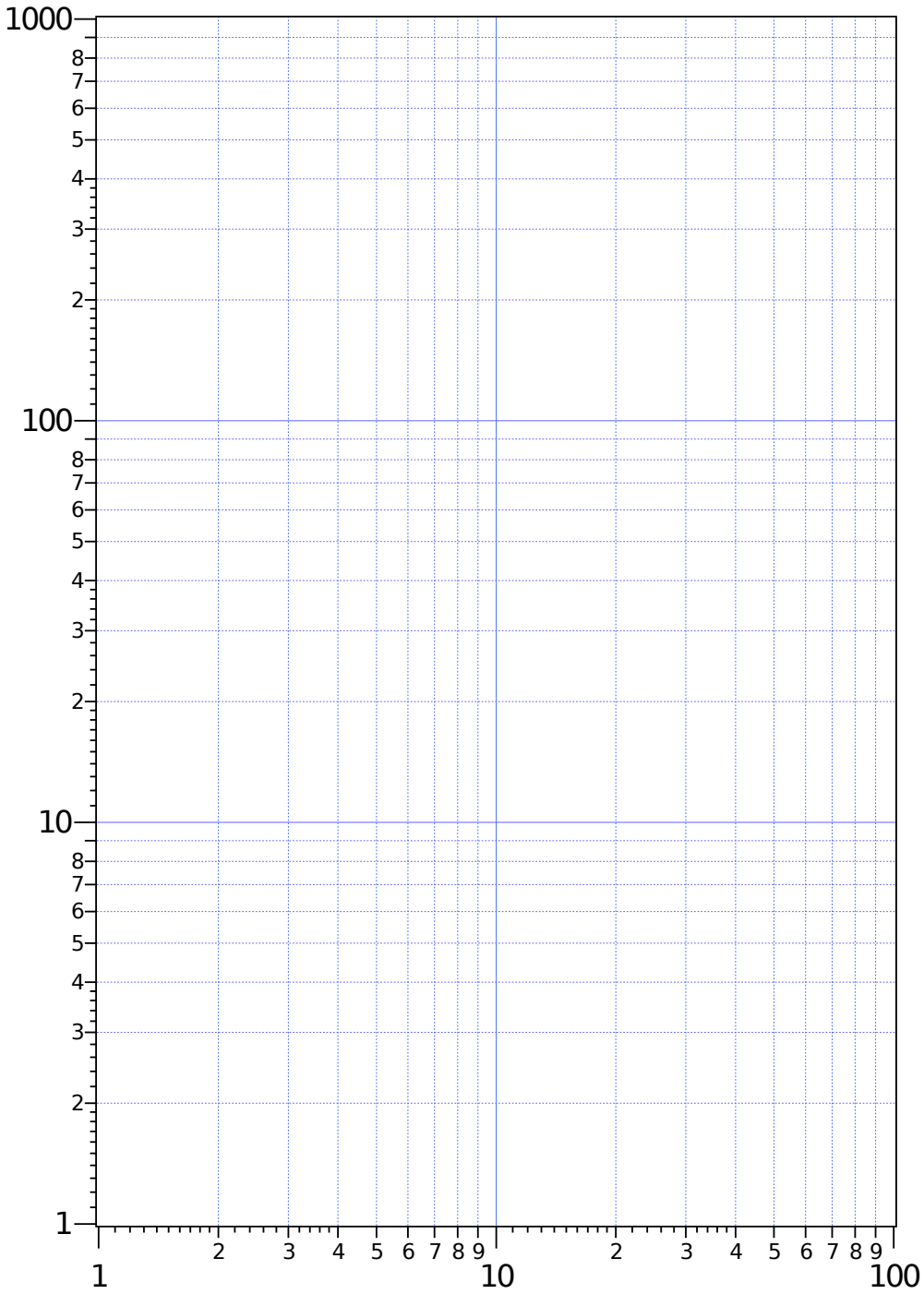
1000
8
7
6
5
4
3
2
100
8
7
6
5
4
3
2
10
8
7
6
5
4
3
2
1
1
2
3
4
5
6
7
8
9
10
2
3
4
5
6
7
8
9
100

F.1 (0.4 pt)

F.2 (0.3 pt)

F.3 (0.2 pt)

F.4 (0.1 pt)

F.5 (0.6 pt)

F.6 (0.6 pt)

F.7 (0.3 pt)

F.8 (0.3 pt)

F.9 (0.1 pt)

F.10 (0.1 pt)