問題 1：二維電子的電導性

Write the numbers from 0 to 9 in the following table:

0	1	2	3	4	5	6	7	8	9

Part A. ”Warm-up” (1 points)

A.1 (0.2 pt)
Drawing:

A.2 (0.4 pt)

I	V	I	V

A.3 (0.1 pt)

A.4 (0.1 pt)

A.5 (0.1 pt)

A.6 (0.1 pt)

B.1 (0.6 pt)

B.2 (0.1 pt)

B.3 (0.4 pt)

C.1 (0.1 pt)

D.1 (3 pt)

D.2 (0.2 pt)

E.1 (1.0 pt)

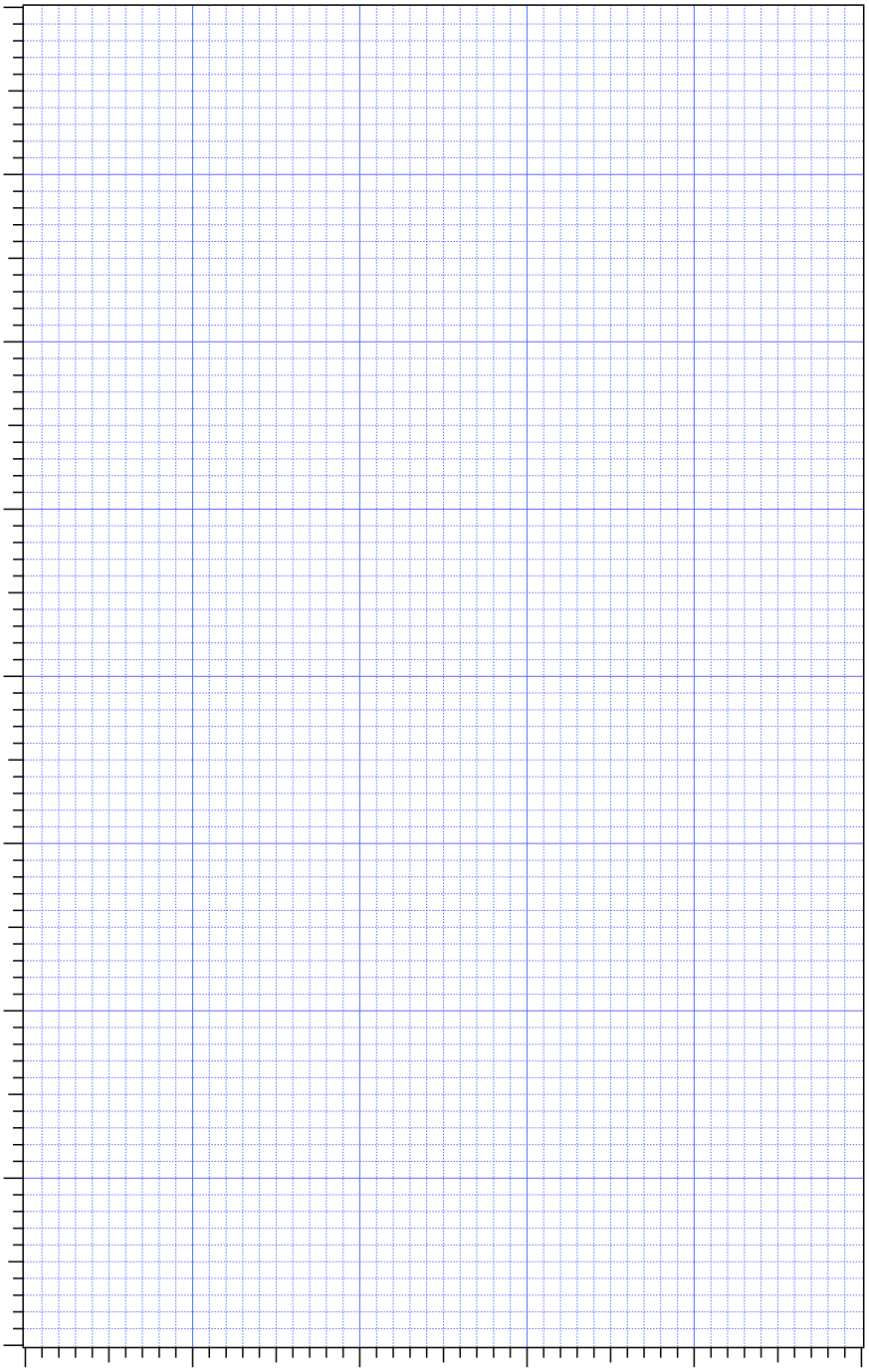

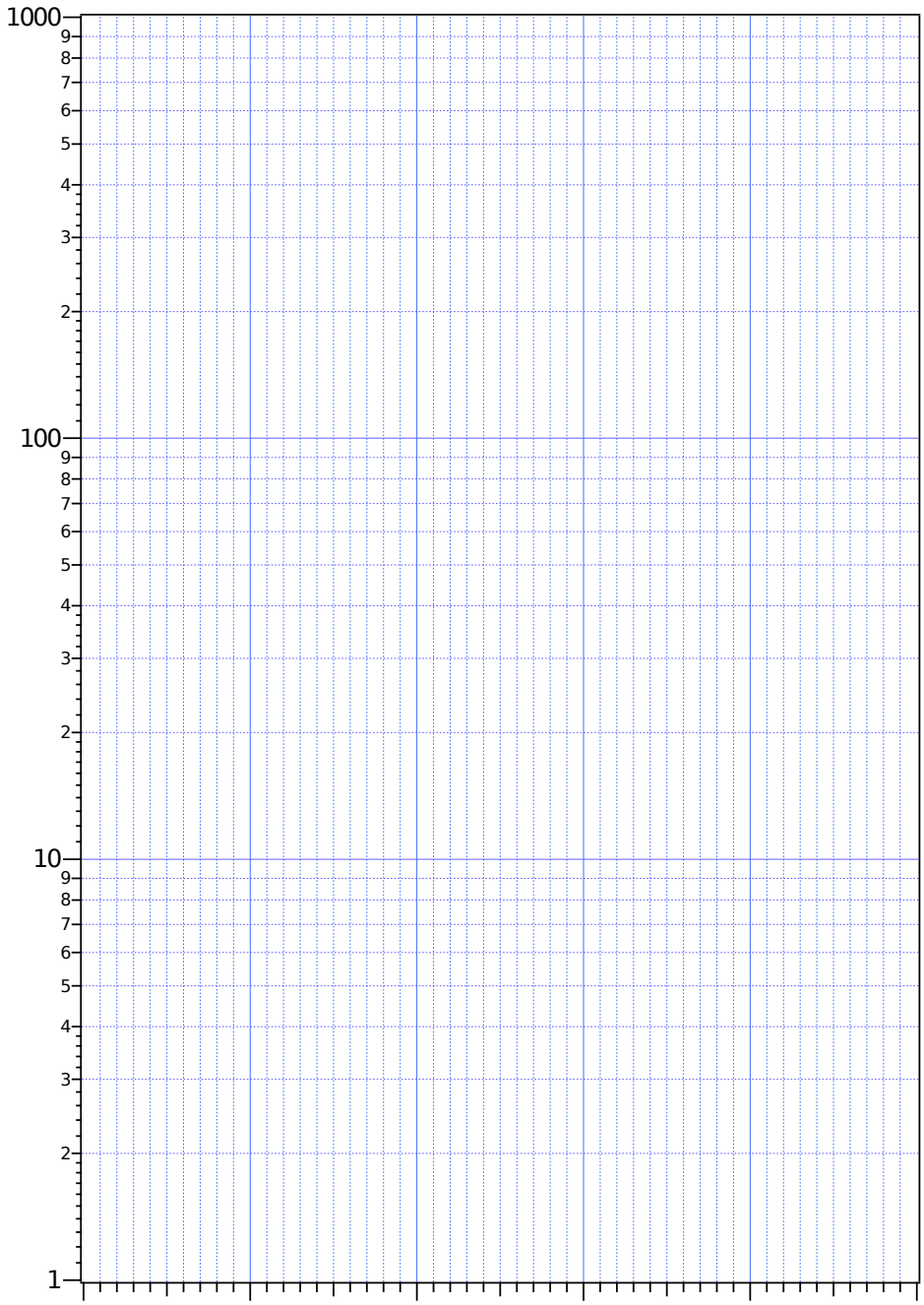

E.2 (0.6 pt)

1000
9
8
7
6
5
4
3
2
100
9
8
7
6
5
4
3
2
10
9
8
7
6
5
4
3
2
1

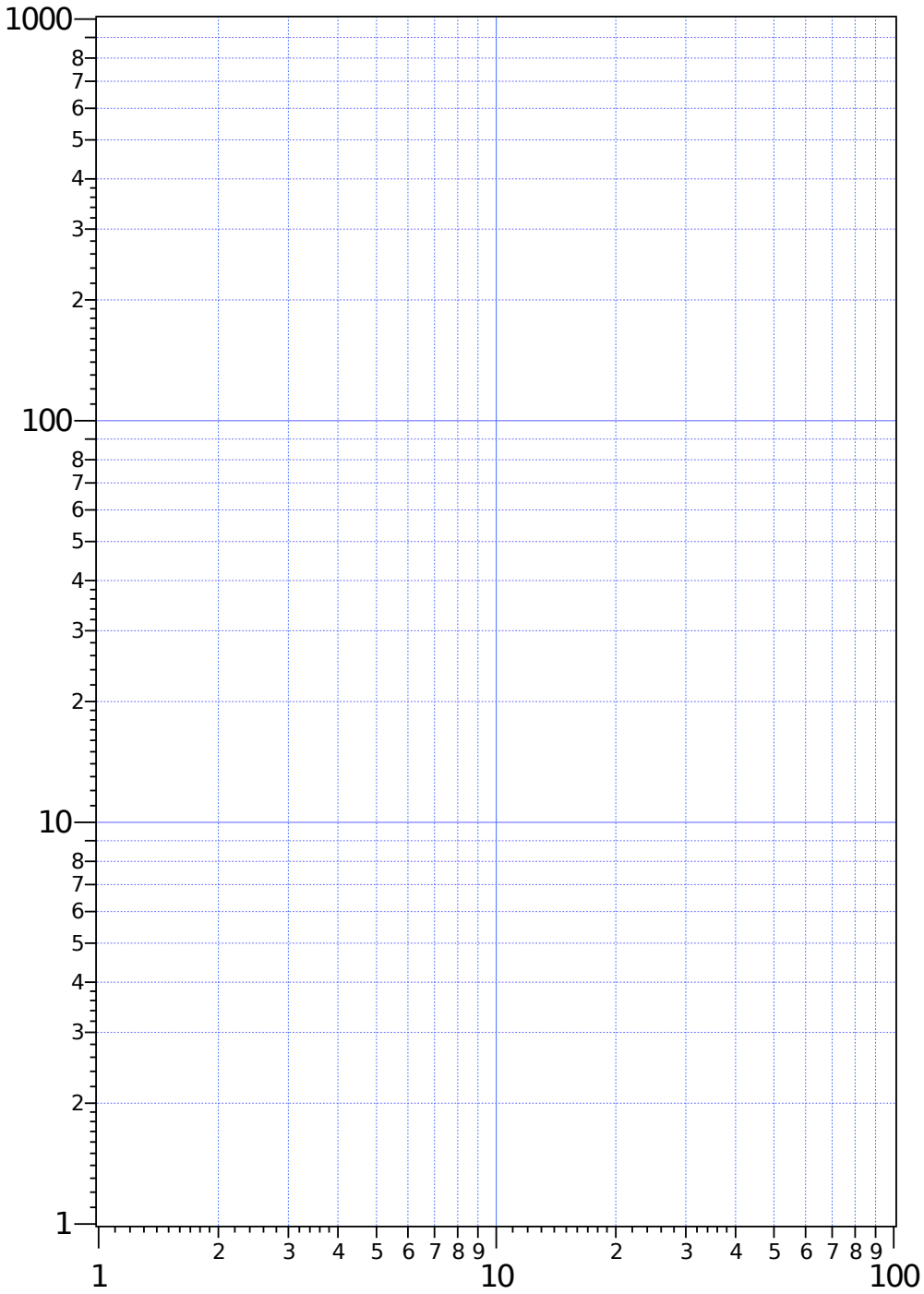
1000
100
10
1
1
10
100

F.1 (0.4 pt)

F.2 (0.3 pt)

F.3 (0.2 pt)

F.4 (0.1 pt)

F.5 (0.6 pt)

F.6 (0.6 pt)

F.7 (0.3 pt)

F.8 (0.3 pt)

F.9 (0.1 pt)

F.10 (0.1 pt)